Identifying Decimals

Look at each of the grids below. They contain 100 squares. Can you write the decimal which is marked in each?

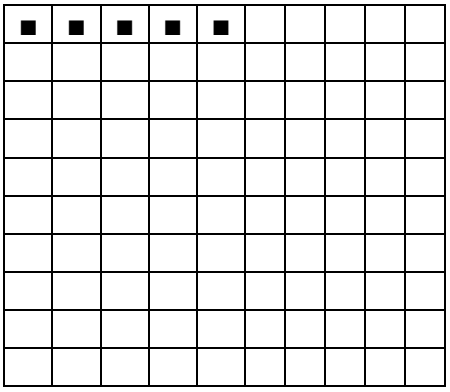

For example – this grids shows 5 squares Marked out of 100. Therefore $\frac{5}{100}$ is shown or 0.05 as a decimal.

Now try and calculate the decimal each of the following shows

1.

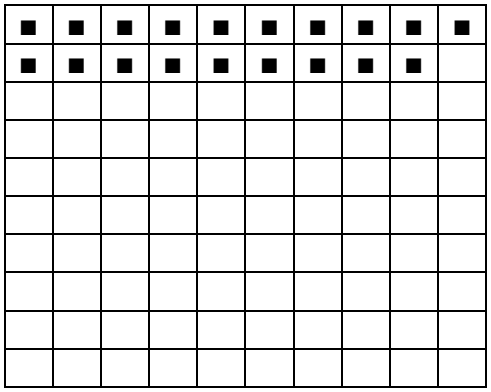

Decimal = _____

2.

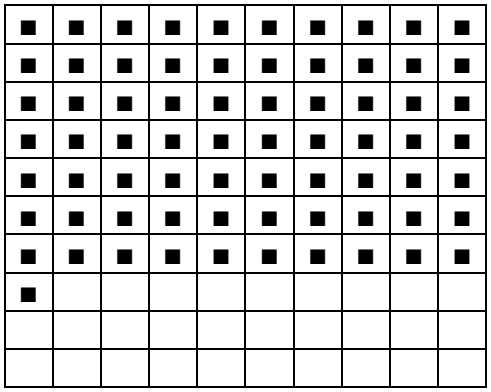

Decimal = _____

3.

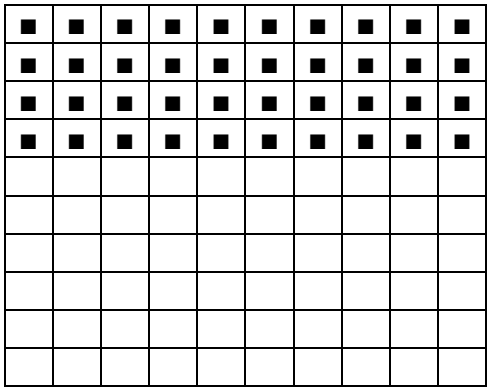

Decimal = _____

4.

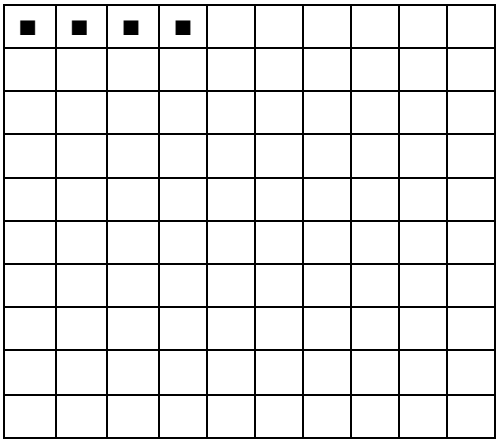

Decimal = _____

5.

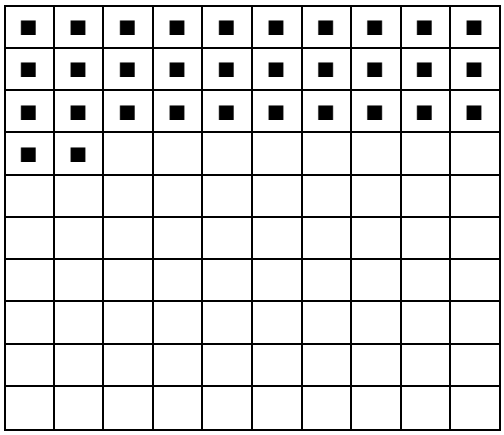

Decimal = _____

Using the grids below, show the following decimals by shading in the correct number of squares.

6.

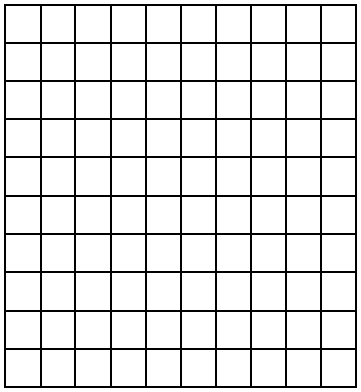

0.29 =

7.

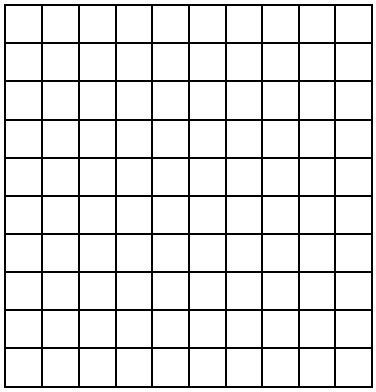

0.43 =

8. 0.6 =

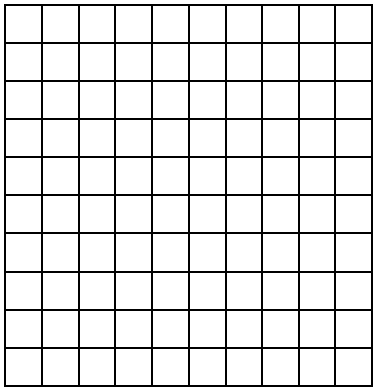

9.

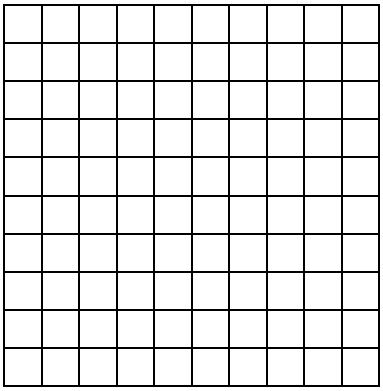

0.51 =

10.

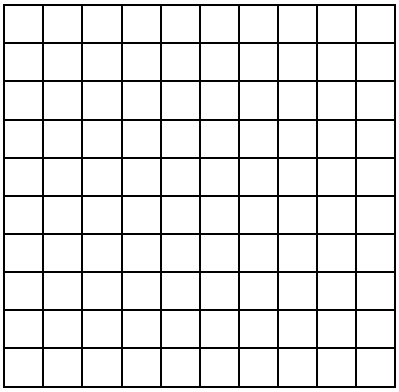

0.03 =

11.

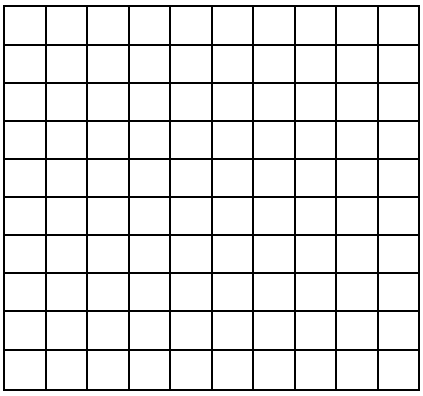

0.99 =